Exercice 1 :

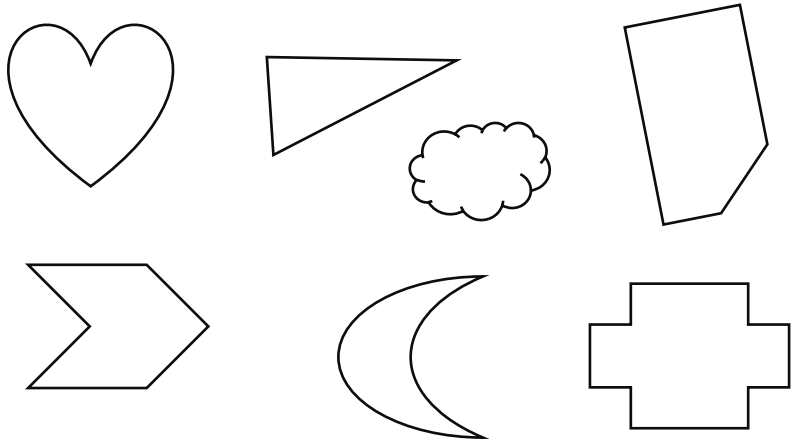

Entoure les figures qui sont des polygones :

Exercice 2 :

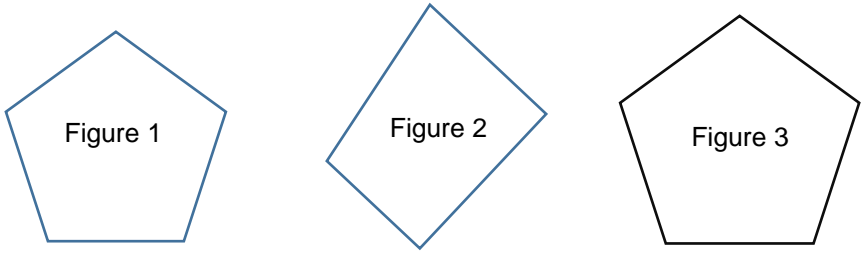

Observe les polygones et complète le tableau :

	Nombre de côtés	Nombre de sommets
Figure 1		
Figure 2		
Figure 3		

Exercice 1 :

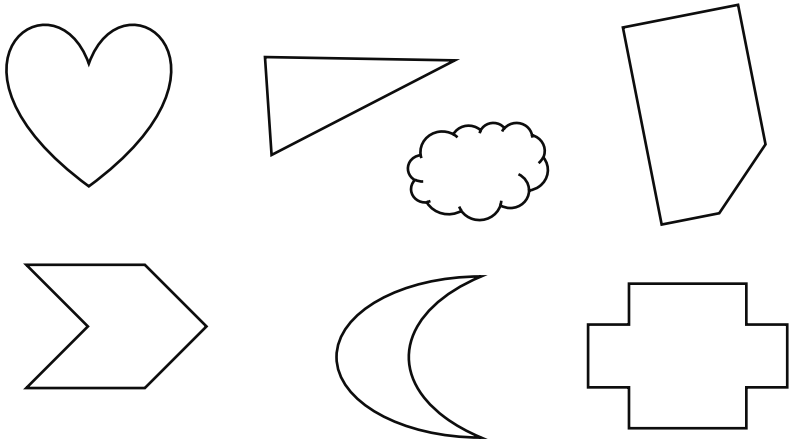

Entoure les figures qui sont des polygones :

Exercice 2 :

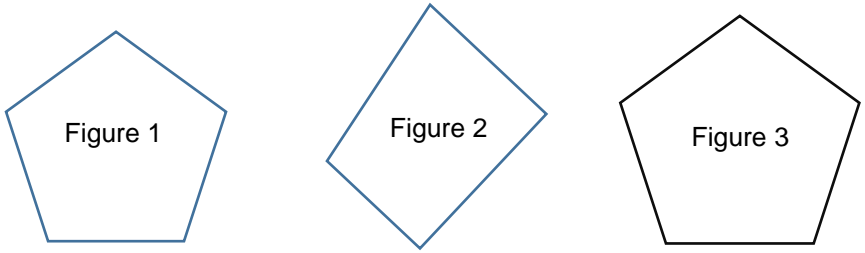

Observe les polygones et complète le tableau :

	Nombre de côtés	Nombre de sommets
Figure 1		
Figure 2		
Figure 3		